Objectives:

- Students will memorize the multiplication table, as evidenced by them passing "minute quizzes."
- Students will multiply whole numbers by fractions, as evidenced by them completing a warm-up worksheet where they do so.
- Students will find the fraction of a collection of objects, as evidenced by them completing a homework assignment where they do so.

Student Materials on Desk Corner:

- Homework #2-18
- Homework Checker
- Readiness Checker

Student Materials for Class:

- Homework Log
- Binder Paper
- Pencils

Teacher Materials:

- "Warm-up 2-19" for each student
- "Minute Quiz 2-19" for each student
- "Homework #2-18" answer key and grading roster for TA
- "Homework #2-19" handout for each student

Homework:

- Homework #2-19

Time	Activity
Before Bell	**DO NOW** As students enter the classroom, shake hands and give them a copy of the **warm-up**. Remind students that there is a minute quiz, so students need to be seated quietly with a pencil when the bell rings.
5 min	**MINUTE QUIZ, HOMEWORK COLLECTION, AND WARM-UP** **Minute Quiz** When the bell rings, quickly go around and put the **minute quiz** on each student's desk, facedown. Then, start everyone on the quiz at the same time and give everyone one minute. While students are working on the quiz, stamp the **readiness checkers** of students who were ready when the bell rang and had their readiness checkers out. **Homework Collection** Instruct the TA go around and collect **homework** and stamp **homework checkers**. Give the TA the answer key and have him or her grade the homework that was collected. **Warm-up** After the minute quiz, students should work on the **warm-up** while you take **attendance**.
35 min	**LESSON: FRACTIONS OF COLLECTIONS** **Notes** Follow the handwritten Cornell Notes. **Homework** Pass out the ""Homework #2-19" handout and have students write down the assignment on their homework logs.
45 min	**ALEKS** Students should continue with **ALEKS**. Use this student work time to **return graded homework**.

Numeracy
Minute Quiz 2-19 A

Name:
Date: Period:

Solve the following multiplication problems. You have exactly one minute!

5 • 7 =	11 • 5 =	6 • 12 =
5 • 12 =	10 • 8 =	11 • 10 =
10 • 2 =	3 • 3 =	10 • 2 =
4 • 6 =	7 • 5 =	2 • 3 =

Numeracy
Minute Quiz 2-19 A

Name:
Date: Period:

Solve the following multiplication problems. You have exactly one minute!

5 • 7 =	11 • 5 =	6 • 12 =
5 • 12 =	10 • 8 =	11 • 10 =
10 • 2 =	3 • 3 =	10 • 2 =
4 • 6 =	7 • 5 =	2 • 3 =

Numeracy
Minute Quiz 2-19 A

Name:
Date: Period:

Solve the following multiplication problems. You have exactly one minute!

5 • 7 =	11 • 5 =	6 • 12 =
5 • 12 =	10 • 8 =	11 • 10 =
10 • 2 =	3 • 3 =	10 • 2 =
4 • 6 =	7 • 5 =	2 • 3 =

Numeracy
Minute Quiz 2-19 B

Name:
Date: Period:

Solve the following multiplication problems. You have exactly one minute!

7 • 8 =	7 • 8 =	4 • 12 =
4 • 7 =	6 • 4 =	2 • 9 =
9 • 9 =	1 • 9 =	11 • 11 =
12 • 7 =	7 • 7 =	12 • 11 =

Numeracy
Minute Quiz 2-19 B

Name:
Date: Period:

Solve the following multiplication problems. You have exactly one minute!

7 • 8 =	7 • 8 =	4 • 12 =
4 • 7 =	6 • 4 =	2 • 9 =
9 • 9 =	1 • 9 =	11 • 11 =
12 • 7 =	7 • 7 =	12 • 11 =

Numeracy
Minute Quiz 2-19 B

Name:
Date: Period:

Solve the following multiplication problems. You have exactly one minute!

7 • 8 =	7 • 8 =	4 • 12 =
4 • 7 =	6 • 4 =	2 • 9 =
9 • 9 =	1 • 9 =	11 • 11 =
12 • 7 =	7 • 7 =	12 • 11 =

Numeracy
Minute Quiz 2-19 C

Name:
Date: Period:

Solve the following multiplication problems. You have exactly one minute!

4 • 7 =	5 • 9 =	7 • 3 =
10 • 8 =	12 • 5 =	12 • 4 =
7 • 10 =	8 • 11 =	1 • 3 =
3 • 4 =	6 • 5 =	8 • 2 =

Numeracy
Minute Quiz 2-19 C

Name:
Date: Period:

Solve the following multiplication problems. You have exactly one minute!

4 • 7 =	5 • 9 =	7 • 3 =
10 • 8 =	12 • 5 =	12 • 4 =
7 • 10 =	8 • 11 =	1 • 3 =
3 • 4 =	6 • 5 =	8 • 2 =

Numeracy
Minute Quiz 2-19 C

Name:
Date: Period:

Solve the following multiplication problems. You have exactly one minute!

4 • 7 =	5 • 9 =	7 • 3 =
10 • 8 =	12 • 5 =	12 • 4 =
7 • 10 =	8 • 11 =	1 • 3 =
3 • 4 =	6 • 5 =	8 • 2 =

Numeracy
Warm-up 2-19

Name:
Date: Period:

Multiply the following special fractions. Remember to simplify your answers.

1) $\frac{3}{4} \cdot 8$

2) $\frac{2}{3} \cdot 6$

3) $\frac{4}{5} \cdot 10$

4) $\frac{5}{7} \cdot 7$

Numeracy
Warm-up 2-19

Name:
Date: Period:

Multiply the following special fractions. Remember to simplify your answers.

1) $\frac{3}{4} \cdot 8$

2) $\frac{2}{3} \cdot 6$

3) $\frac{4}{5} \cdot 10$

4) $\frac{5}{7} \cdot 7$

Tom Wong
11/28/08

Fractions of Collections

Section→ <u>Introduction</u>

So far, we've been finding fractions of one whole.

Ex: 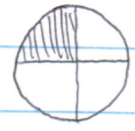 $= \frac{1}{4}$

Today, we'll be finding fractions of collections (a bunch of) objects.

To do this, we will use the following fact: "of" means multiply.

Section→ <u>Examples</u>

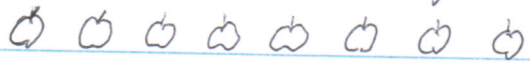

Ex: Find three-fourths of the following collection of apples:

There are 8 apples. So, we are finding three-fourths of $8 = \frac{3}{4} \cdot 8 = \frac{3}{4} \cdot \frac{8}{1} = \frac{24}{4} = 6$.

So, the answer is $\boxed{\text{6 apples}}$

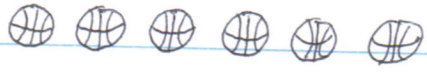

Ex: Find two-thirds of the following collection of basketballs:

$\frac{2}{3} \cdot 6 = \frac{2}{3} \cdot \frac{6}{1} = \frac{12}{3} = \boxed{\text{4 basketballs}}$

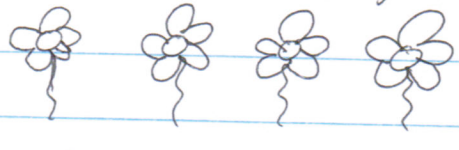

Ex: Find three-halves of the following collection of flowers:

$\frac{3}{2} \cdot 4 = \frac{3}{2} \cdot \frac{4}{1} = \frac{12}{2} = \boxed{\text{6 flowers}}$

Name _____

Explore a Fraction of a Set

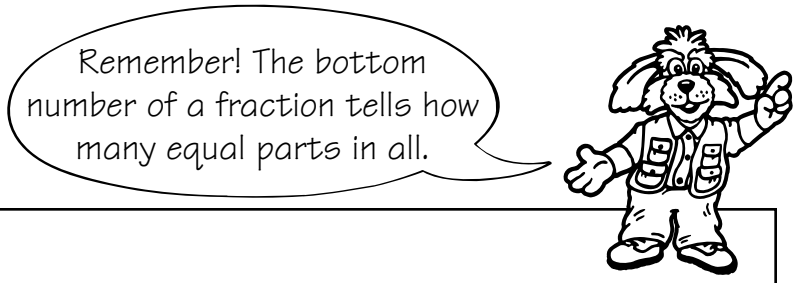

1. Draw 5 leaves. Color some orange. Color the rest brown. What fraction is brown?	_____ are brown
2. Draw 8 bows. Color some red. Color some blue. Color the rest green. What fraction is blue?	_____ are blue
3. Draw 6 bananas. Color some yellow. Color the rest green. What fraction is green?	_____ are green
4. Draw 10 circles. Color some red. Color some green. Color some orange. Color the rest purple. What fraction is red?	_____ are red
5. Draw 12 apples. Color 6 red. Color some green. Color the rest yellow. What fraction is yellow?	_____ are yellow

Notes for Home Your child explored fractions of sets. *Home Activity:* Have your child tell what fraction of the apples in Exercise 5 are green and what fraction is red.

© Scott Foresman Addison Wesley

Name _____

Explore a Fraction of a Set

Answers will vary.

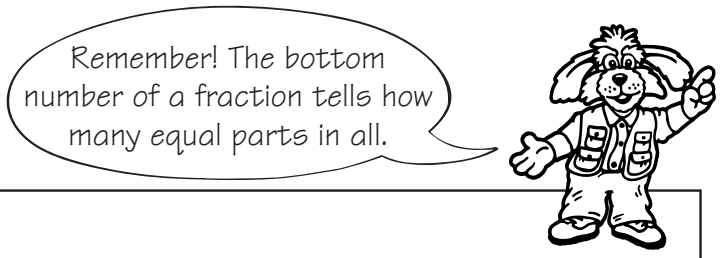

1. Draw 5 leaves. Color some orange. Color the rest brown. What fraction is brown?	_____ are brown
2. Draw 8 bows. Color some red. Color some blue. Color the rest green. What fraction is blue?	_____ are blue
3. Draw 6 bananas. Color some yellow. Color the rest green. What fraction is green?	_____ are green
4. Draw 10 circles. Color some red. Color some green. Color some orange. Color the rest purple. What fraction is red?	_____ are red
5. Draw 12 apples. Color 6 red. Color some green. Color the rest yellow. What fraction is yellow?	_____ are yellow

Notes for Home Your child explored fractions of sets. *Home Activity:* Have your child tell what fraction of the apples in Exercise 5 are green and what fraction is red.

© Scott Foresman Addison Wesley

Numeracy
Homework #2-19 – Fractions of Collections

Name:
Date: Period:

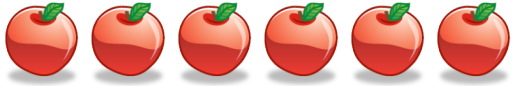

Ex: Find one-third of the following collection of apples:

$\frac{1}{3}$ of $6 = \frac{1}{3} \cdot 6 = \frac{1}{3} \cdot \frac{6}{1} = \frac{6}{3} = 2$ apples

1)

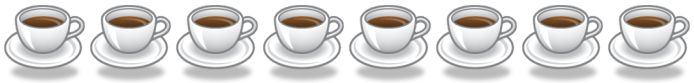

Find one-fourth of the following collection of cups:

2)

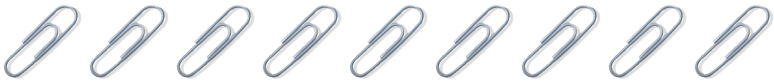

Find two-thirds of the following collection of paper clips:

3)

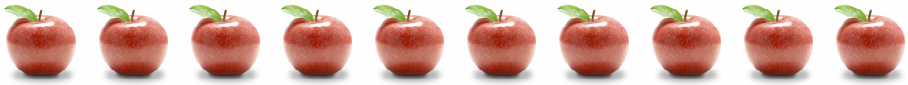

Find three-fifths of the following collection of apples:

4)

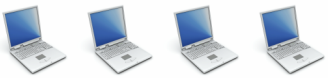

Find one-half of the following collection of laptops:

5)

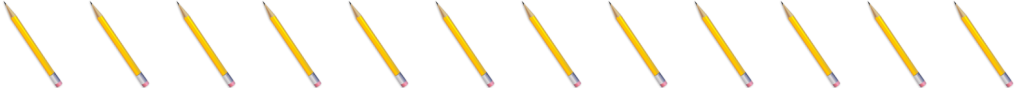

Find two-thirds of the following collection of pencils:

6)

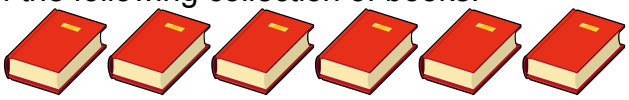

Find three-halves of the following collection of books:

7)

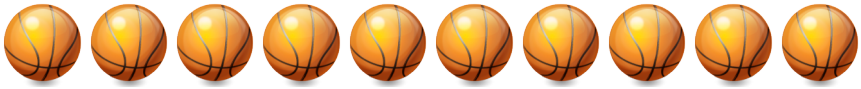

Find two-fifths of the following collection of basketballs:

more on back

8)

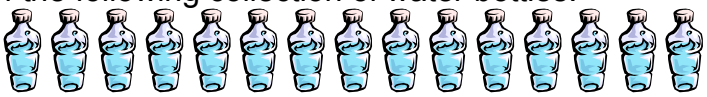

Find two-thirds of the following collection of water bottles:

9)

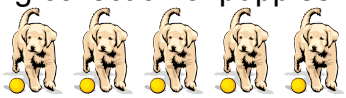

Find three-fifths of the following collection of puppies:

10)

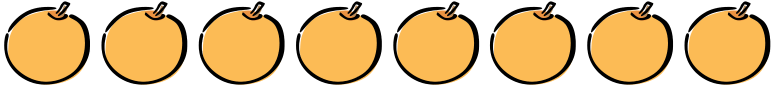

Find one-half of the following collection of oranges:

11)

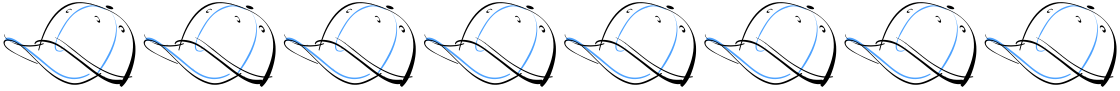

Find three-fourths of the following collection of hats:

12)

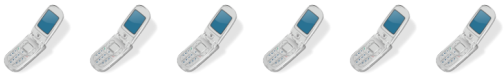

Find one-third of the following collection of cell phones:

13)

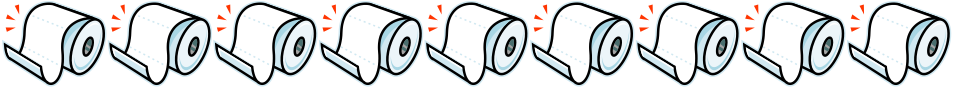

Find two-thirds of the following collection of toilet paper:

14)

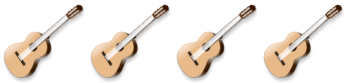

Find one-half of the following collection of guitars:

15)

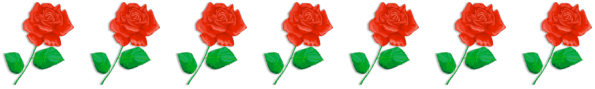

Find five-sevenths of the following collection of roses: